The eruption of Vesuvius

Student's name :

1. <u>In part 1 of the game, which warning signs of the eruption</u> did you see? Looking at the images on page 2, complete this table following the example given for the Domus:

Locations	**N° images**	**Warning signs**
Domus	a.	- Earthquake topples statuette of the god Lare
Forum		-
Pistrinum		-
Theatre		-
Thermal baths		- -
Caupona		- - - - -

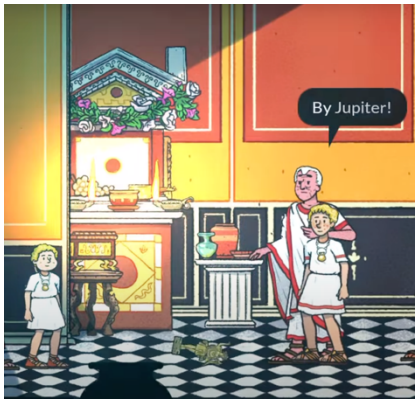

a.

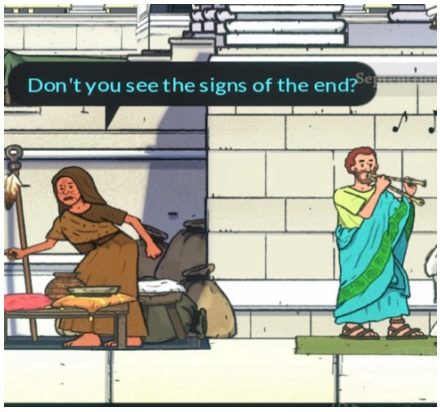

b.

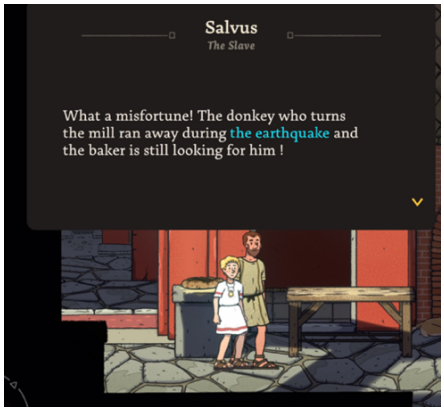

c.

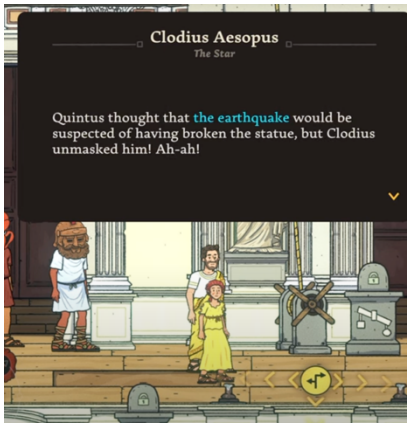

d.

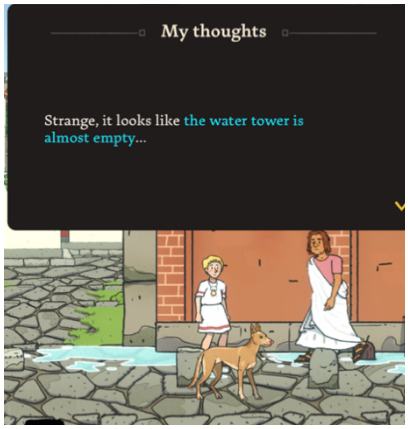

e.

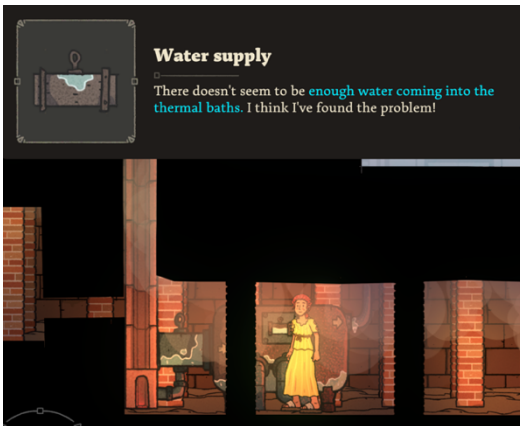

f.

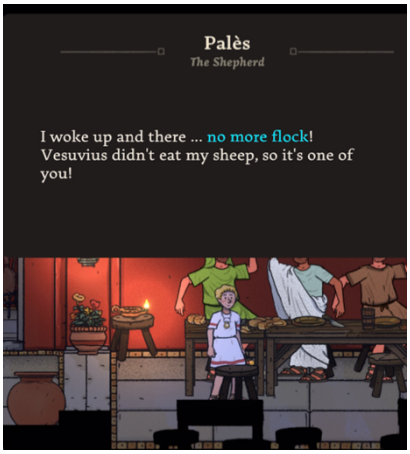

g.

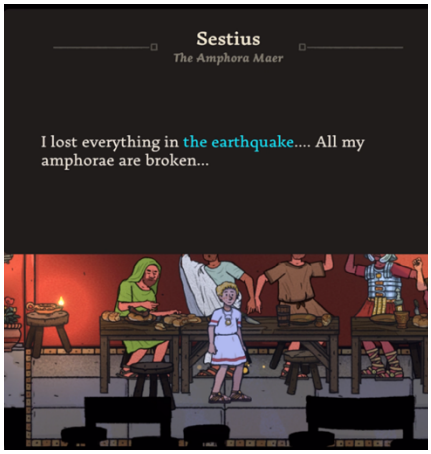

h.

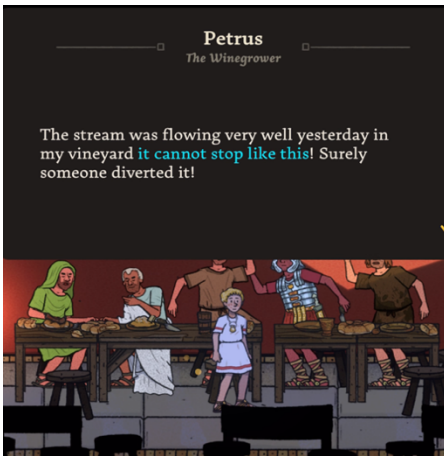

i.

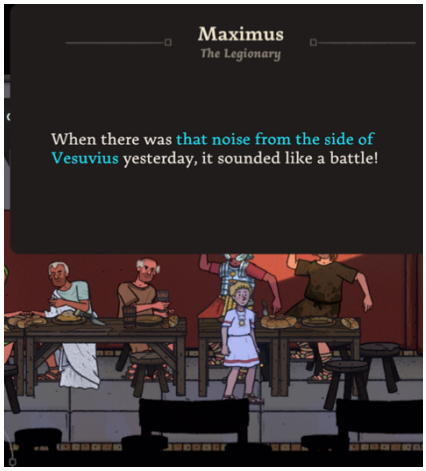

j.

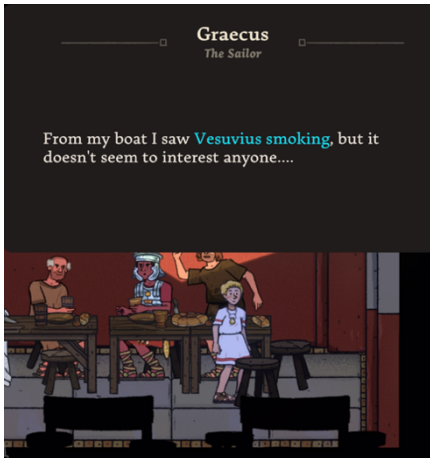

k.

2. <u>During the rescue of the inhabitants, which signs of the eruption</u> did you see and how did the inhabitants react?

	Character	Problem	Item used
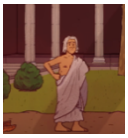	Aristotle (tutor, in the palestra)		
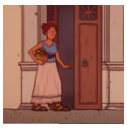	Ascula (owner of the fast-food, in the street)		
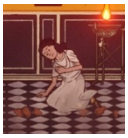	The mother (in the house)		
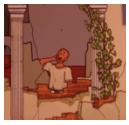	Stallianus (thermal engineer, in the street)		
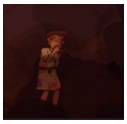	Picassus (painter/ baker's son, in the smoke)		
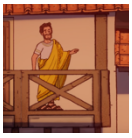	Clodius (actor, on the balcony)		
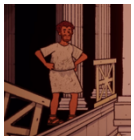	Dromo (servant, on the 1st floor of the forum portico)		

3. What are the 3 main dangers that Flavius/Flavia has to avoid in order to escape?

a. ……..

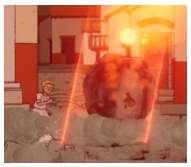

……..

b. ……..

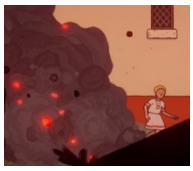

……..

c. ……..

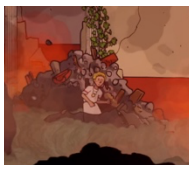

……..